LO: Comparing representations of 2-digit numbers

Learning Task 1

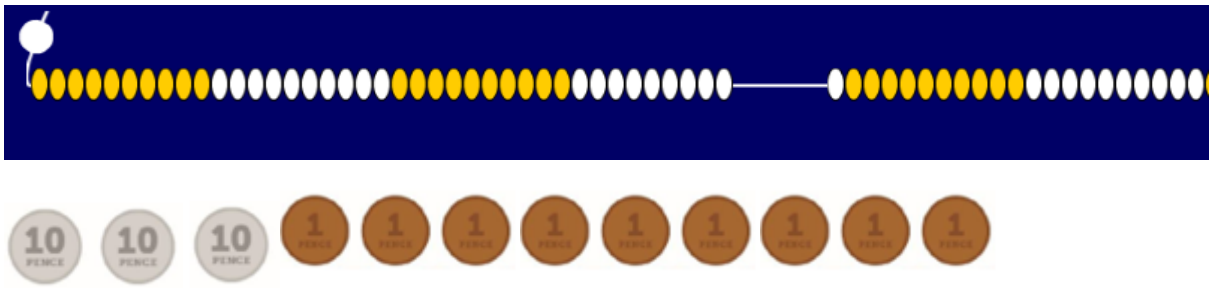

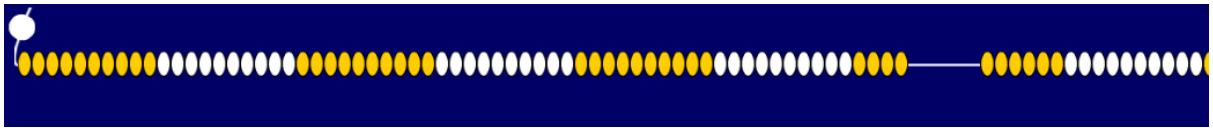

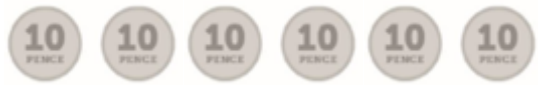

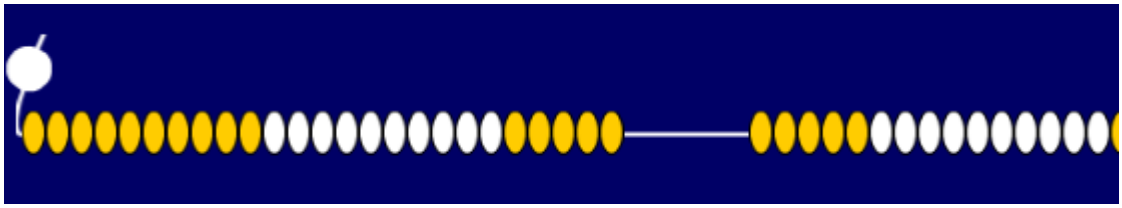

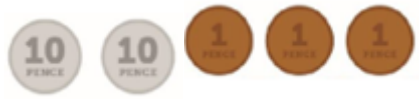

Are the numbers the same on the beadstring and pennies?

Learning Task 2

Write the value of the coins.

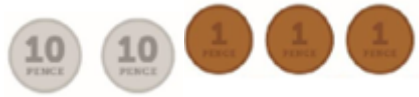

=

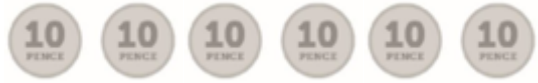

=

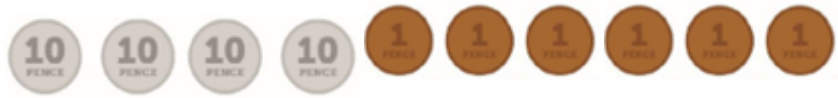

=

Learning Task 3

Represent the following using cubes and tens rods.

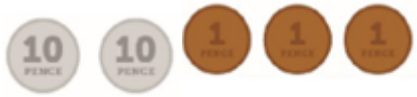

=

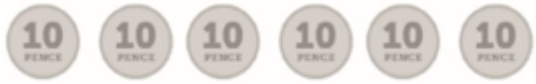

=

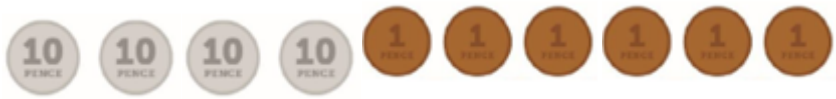

=

Destination Question

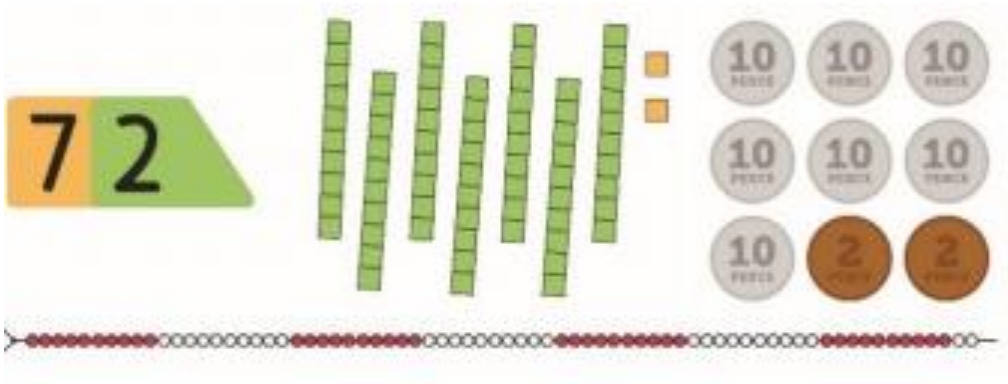

Which is the odd one out? Can you explain why?